Funktionstraining

Optik

Optische Differenzierung OD

Arbeitsblatt OD 19

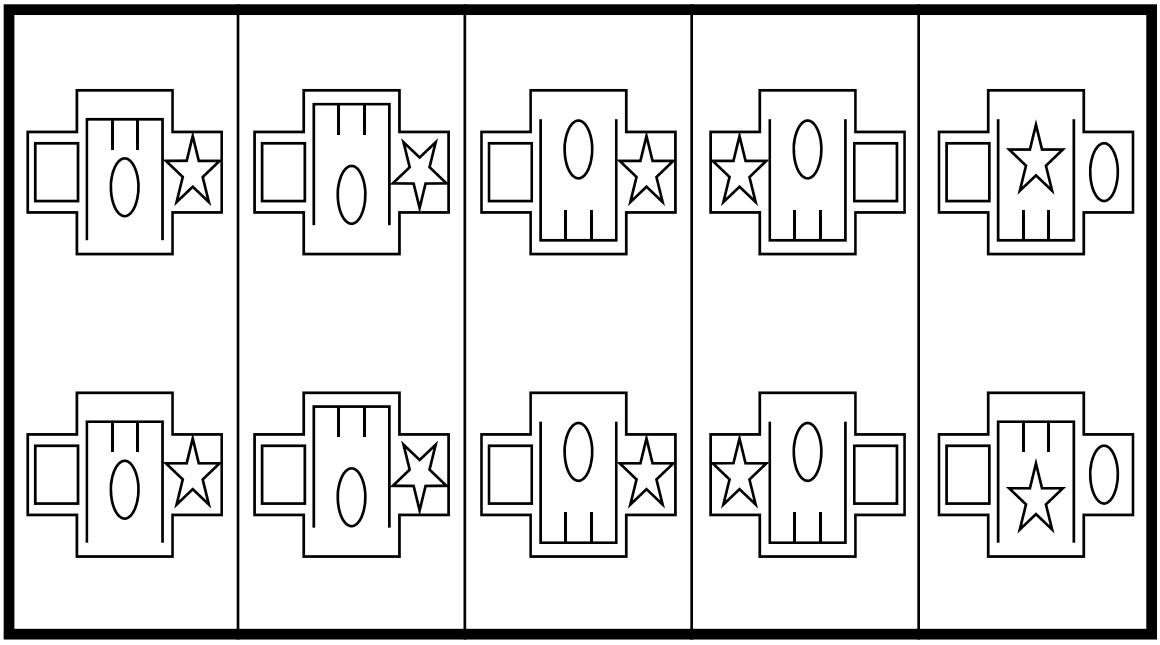

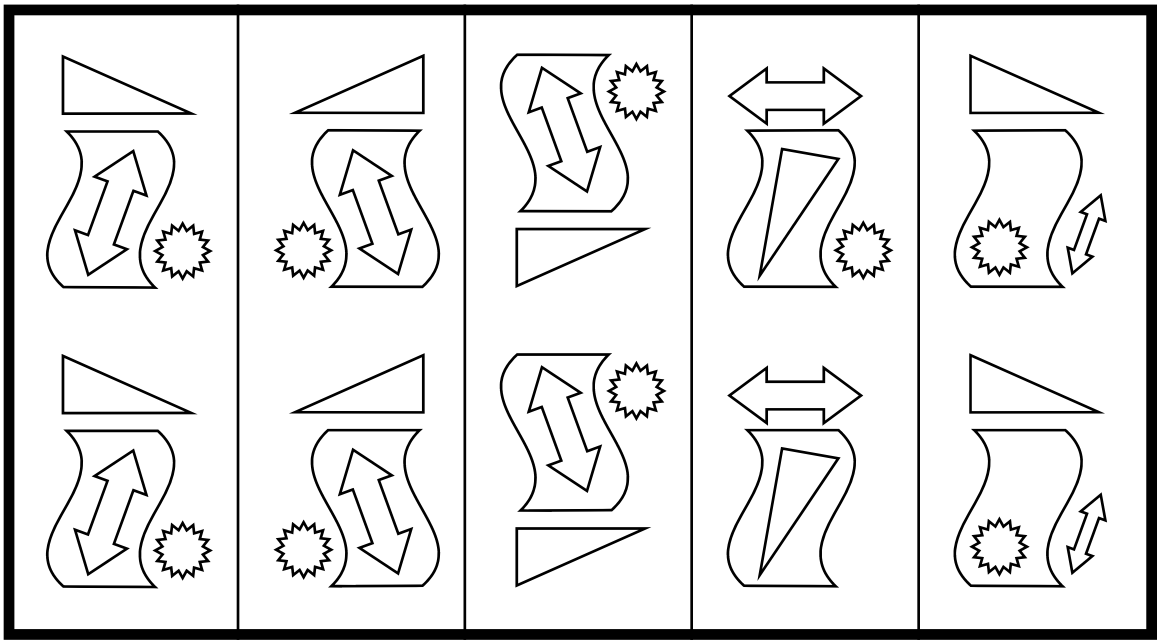

Vergleiche die jeweils untereinanderliegenden Bilder miteinander. Welches davon ist nicht gleich?

Legasthenie - Training nach der AFS-Methode © 2008 DRC AG

Arbeitsblatt OD 20

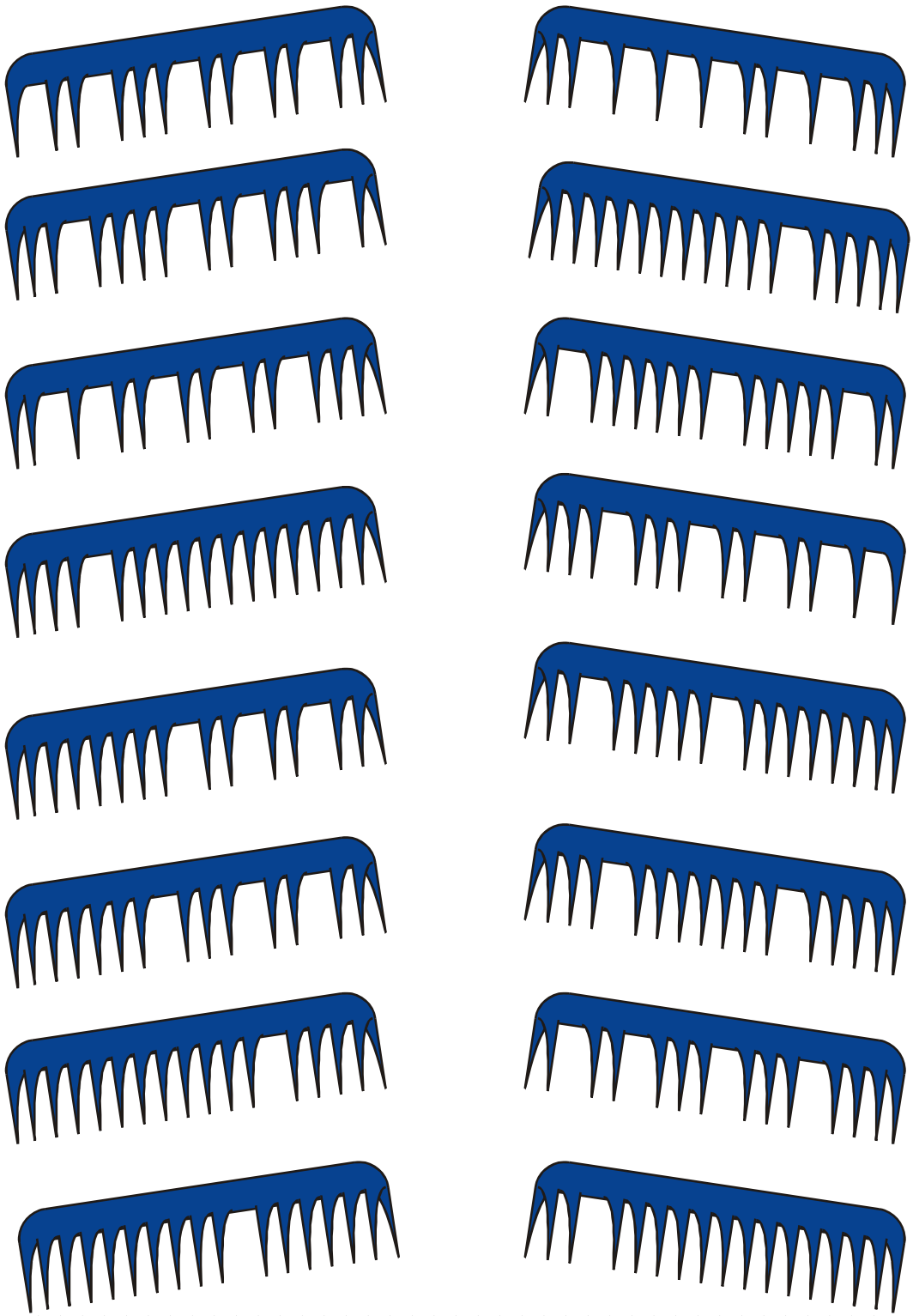

Kreise jene Kämme ein, denen zwei Zacken fehlen, und streiche jene Kämme durch, denen fünf Zähne fehlen.

Legasthenie - Training nach der AFS-Methode © 2008 DRC AG

Arbeitsblatt OD 32

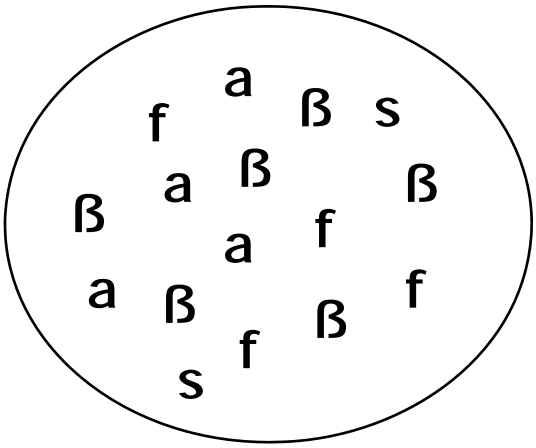

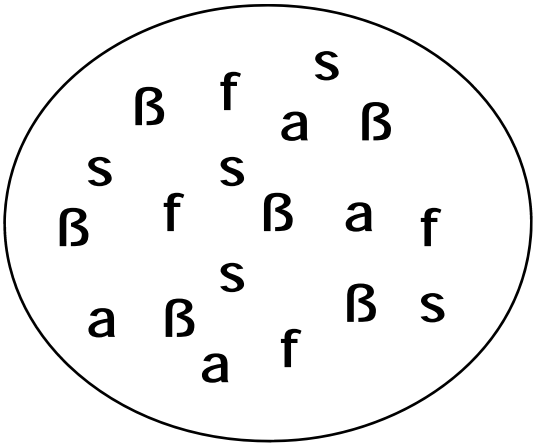

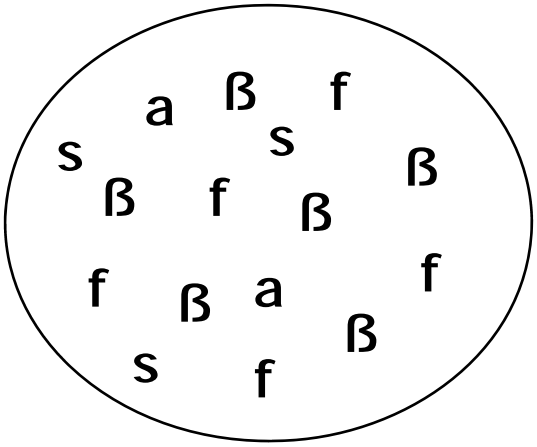

Suche alle ß aus den Kreisen heraus und fahre jedem einzelnen ß nach.

Legasthenie - Training nach der AFS-Methode © 2008 DRC AG

Arbeitsblatt OD 33

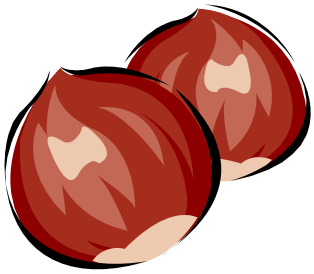

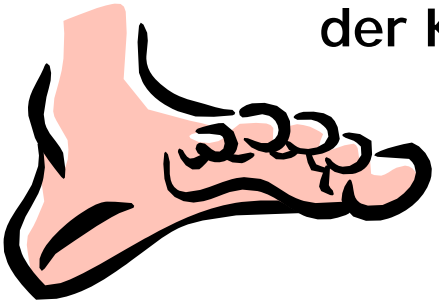

Trage die Wörter in die Liste ein.

der Schuss

der Schoß

die Nuss

der Gruß

die Straße

der Kuss

der Fuß

der Fluss

ss	ß
_____	_____
_____	_____
_____	_____
_____	_____

Legasthenie - Training nach der AFS-Methode © 2008 DRC AG

Arbeitsblatt OD 35

Trage die Buchstaben - ihrer Anzahl nach - unten in die Kästchen ein. Zeichne den Begriff dann in den Kreis.

D E L E L E U L U E E N D L U E

1	3	2	6	4

Legasthenie - Training nach der AFS-Methode © 2008 DRC AG

Arbeitsblatt OD 36

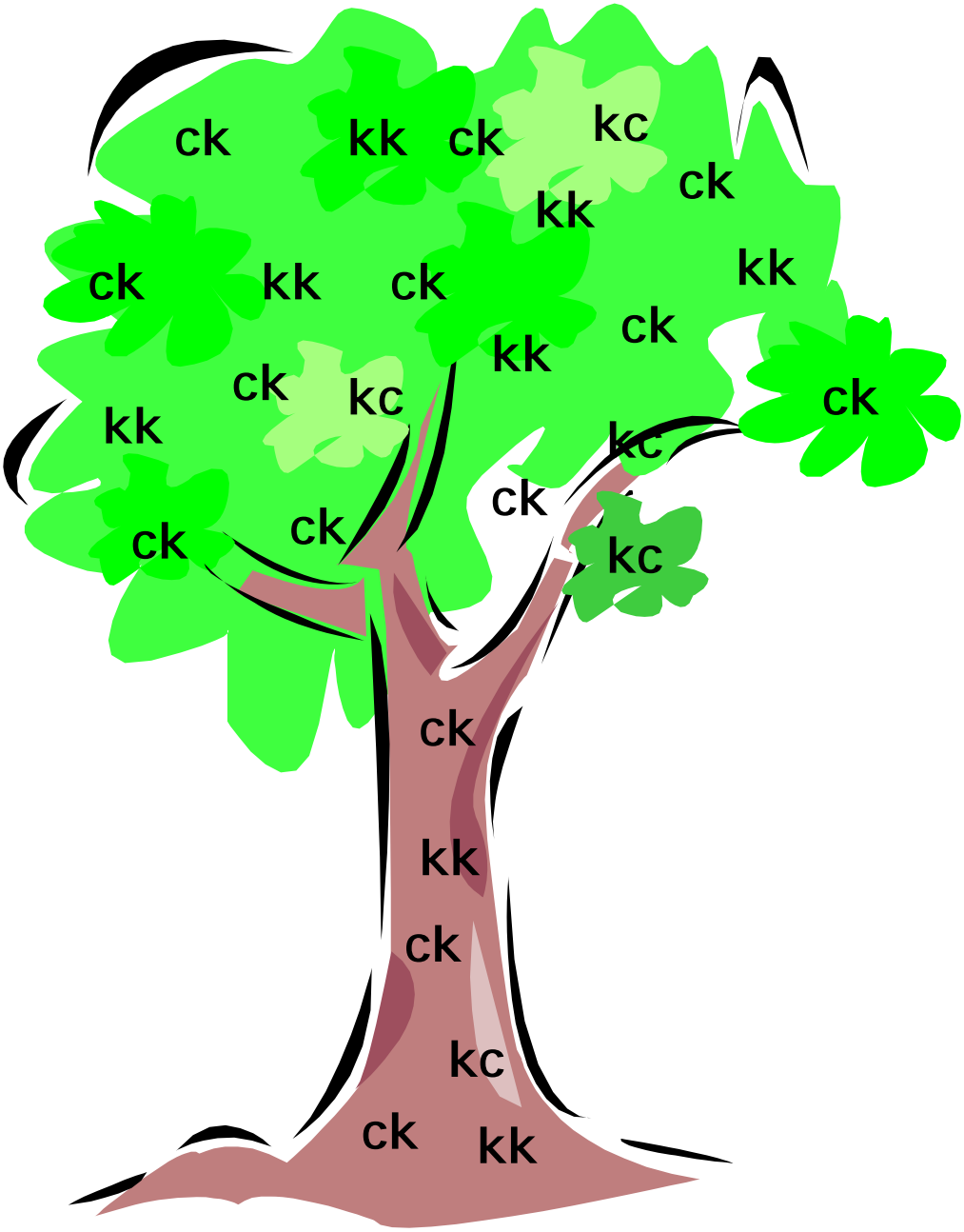

Kreise alle ck, die du am Baum findest, mit einem Stift ein.

Legasthenie - Training nach der AFS-Methode © 2008 DRC AG