Zehner

Zähle jeweils die Punkte im rechten Kasten.

Danach fülle den Zehner auf indem du in den linken Kasten die fehlenden Punkte einzeichnest und sie dabei zählst.

INSTITUT FÜR LERNFÖRDERUNG UND KOMMUNIKATION

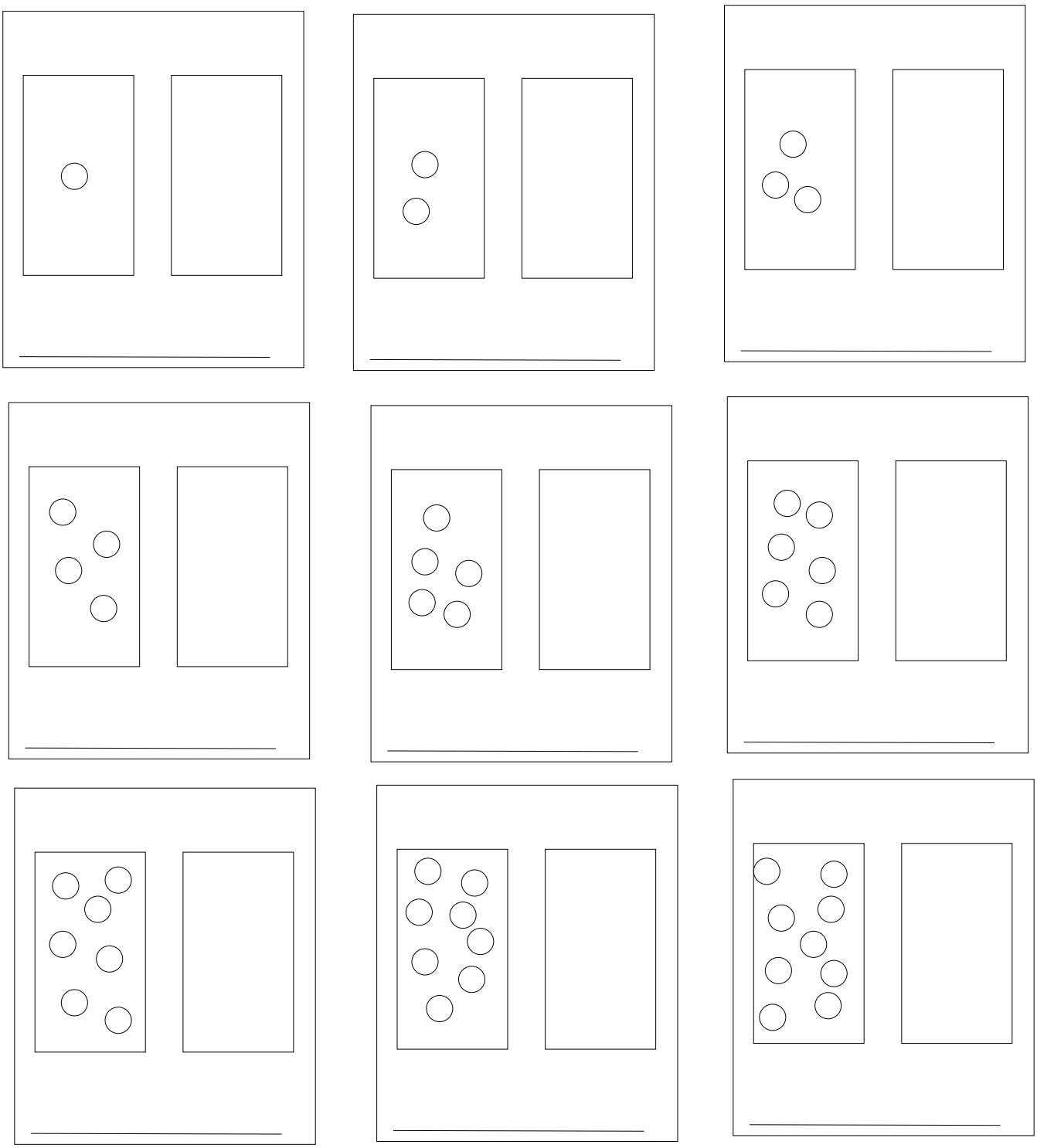

Esther Borggrefe . Diplom-Pädagogin . An den Drei Eichen 41 . 53757 Sankt Augustin
02241.148 43 93 . mail@lernfoerderung.net . www.lernfoerderung.net

INSTITUT FÜR LERNFÖRDERUNG UND KOMMUNIKATION

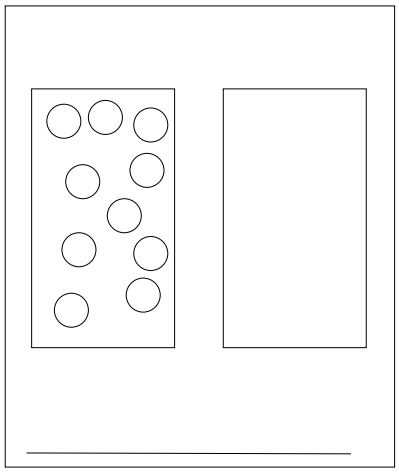

Esther Borggrefe . Diplom-Pädagogin . An den Drei Eichen 41 . 53757 Sankt Augustin
02241.148 43 93 . mail@lernfoerderung.net . www.lernfoerderung.net

INSTITUT FÜR LERNFÖRDERUNG UND KOMMUNIKATION

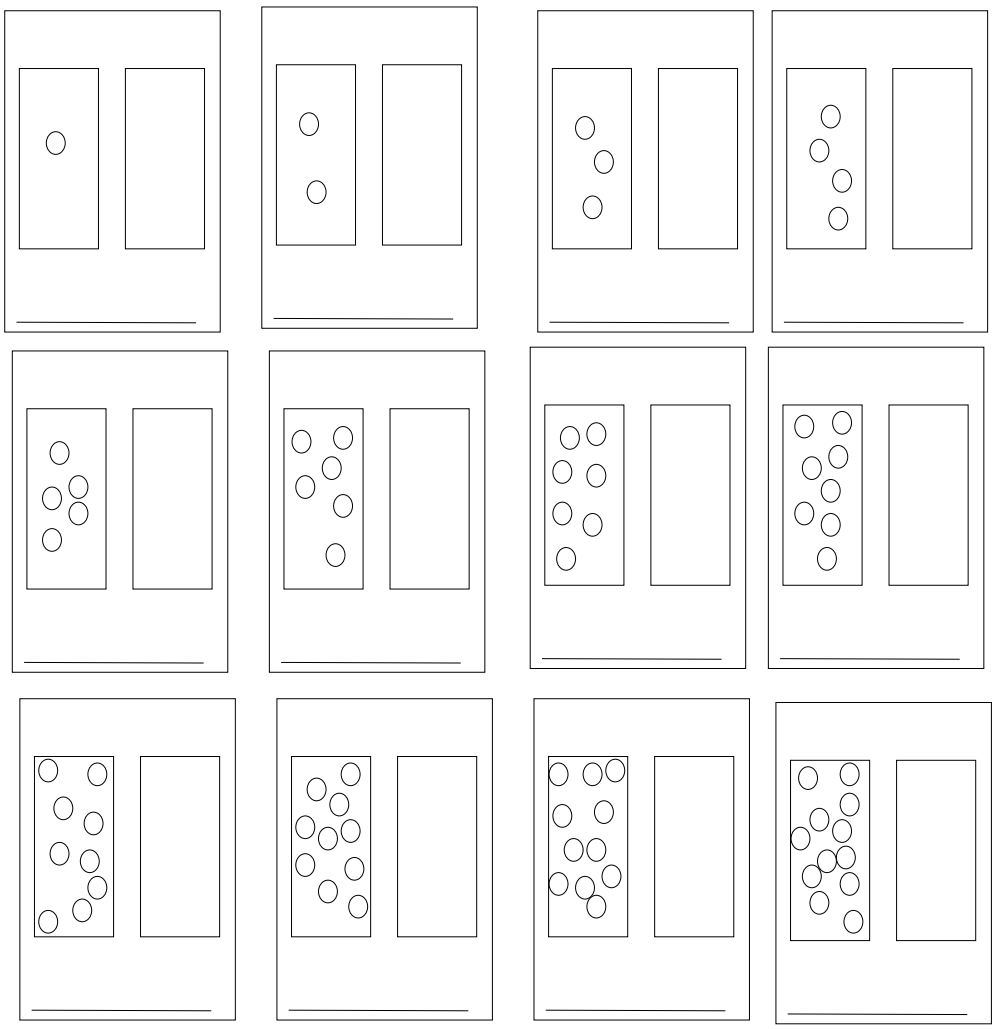

Zwanziger

Zähle jeweils die Punkte im rechten Kasten.

Danach fülle den Zwanzigerr auf indem du in den linken Kasten die fehlenden Punkte einzeichnest und sie dabei zählst.

Esther Borggrefe . Diplom-Pädagogin . An den Drei Eichen 41 . 53757 Sankt Augustin
02241.148 43 93 . mail@lernfoerderung.net . www.lernfoerderung.net

INSTITUT FÜR LERNFÖRDERUNG UND KOMMUNIKATION

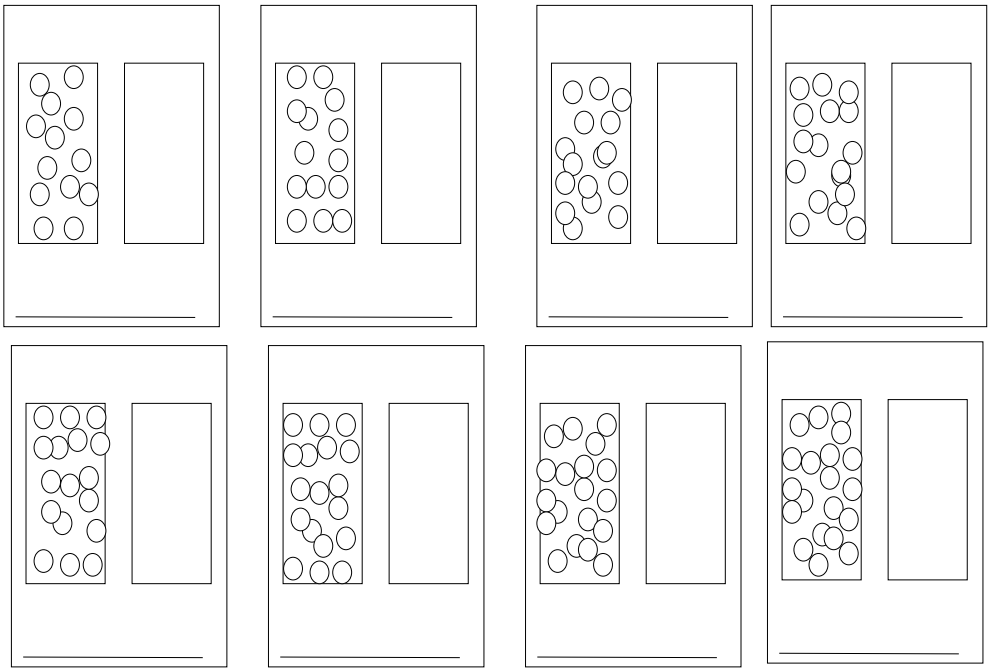

Esther Borggrefe . Diplom-Pädagogin . An den Drei Eichen 41 . 53757 Sankt Augustin
02241.148 43 93 . mail@lernfoerderung.net . www.lernfoerderung.net