Ergänze zu 10

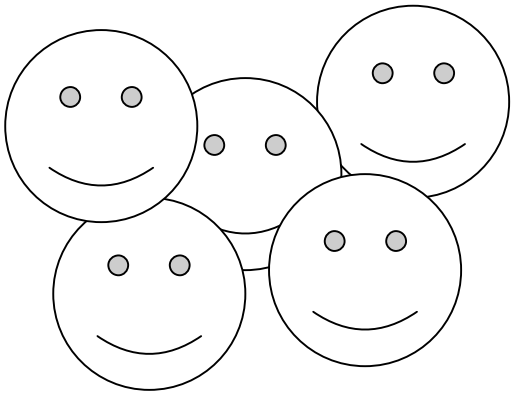

Die Rechenaufgabe lautet: _____

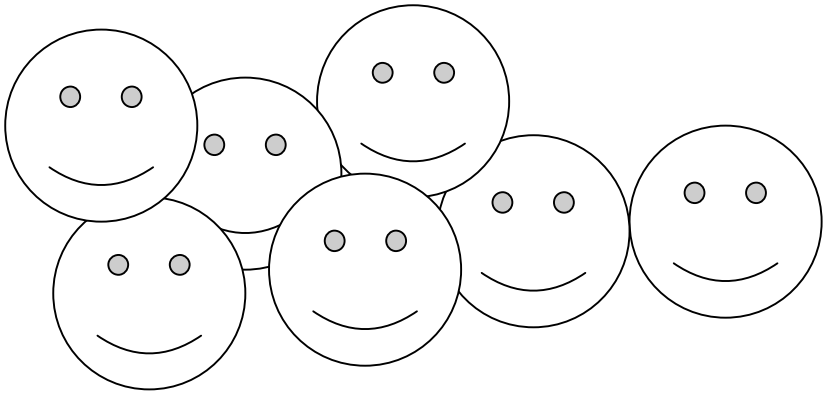

Die Rechenaufgabe lautet: _____

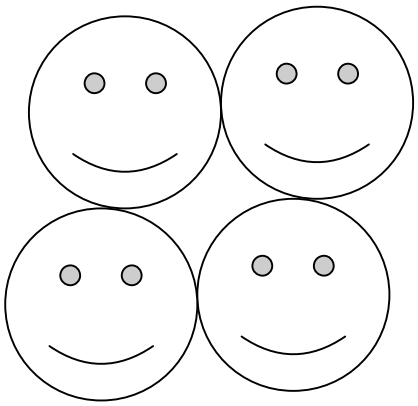

Die Rechenaufgabe lautet: _____

© Monika Juraschek